Equal groups (2)

Maths worksheets from urbrainy.com

1.

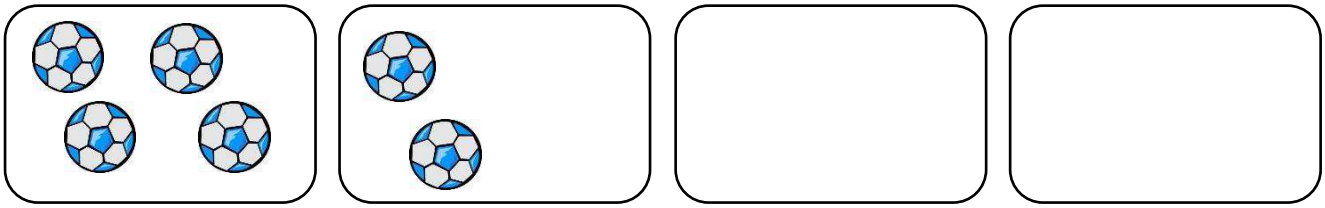

Sammy is drawing 4 equal groups of 4. Please can you complete his drawing.

2.

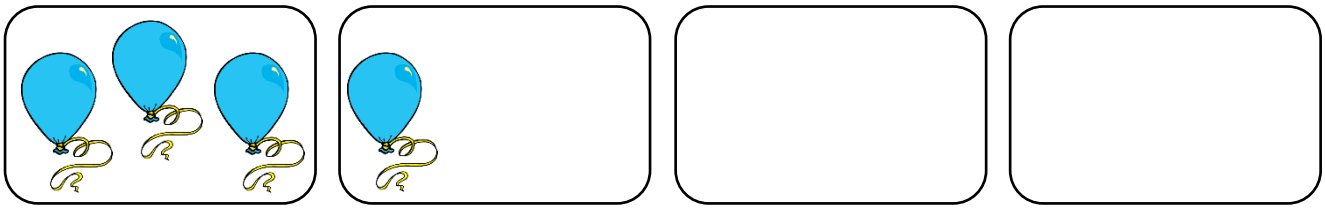

Aris is drawing 4 equal groups of 3. Please can you complete his drawing.

3.

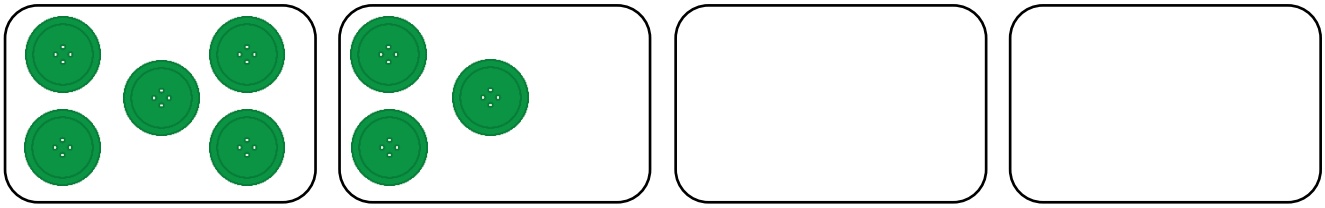

Linda is drawing 4 equal groups of 5. Please can you complete her drawing.

4.

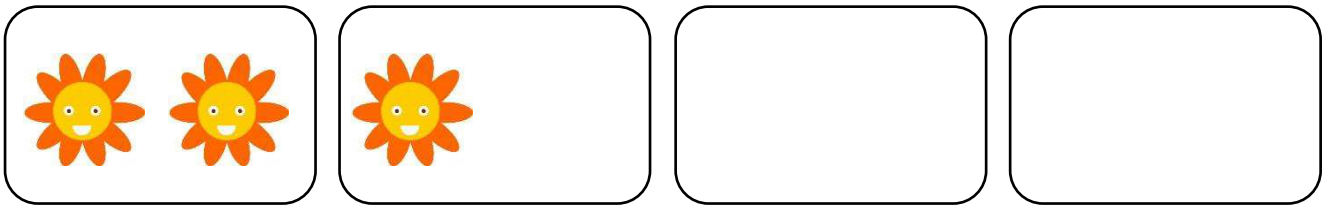

Rose is drawing 4 equal groups of 2. Please can you complete her drawing.

Name:

© URBrainy.com
some images © Graphics Factory.com

Equal groups (2)

Maths worksheets from urbrainy.com

1.

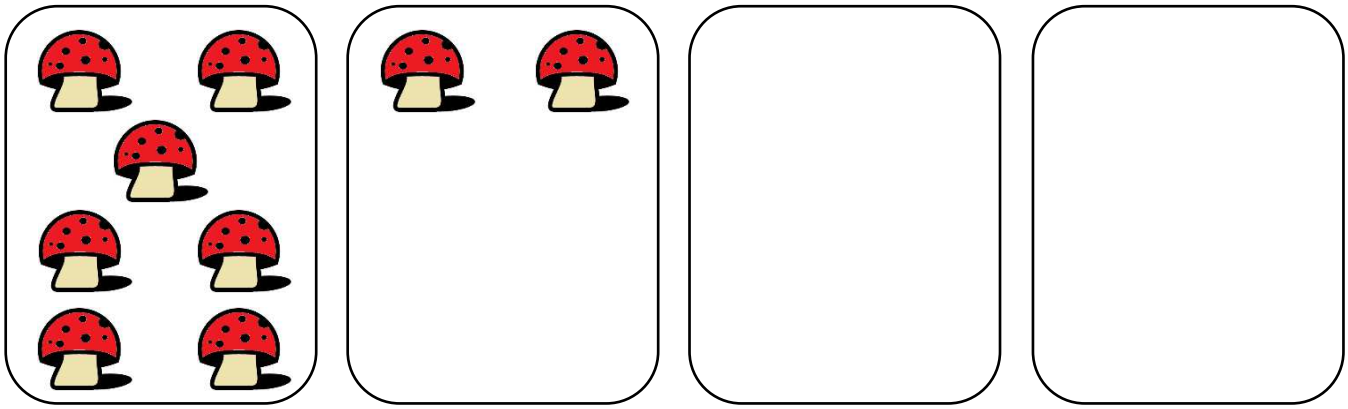

Irit is drawing 4 equal groups of 7. Please can you complete her drawing.

2.

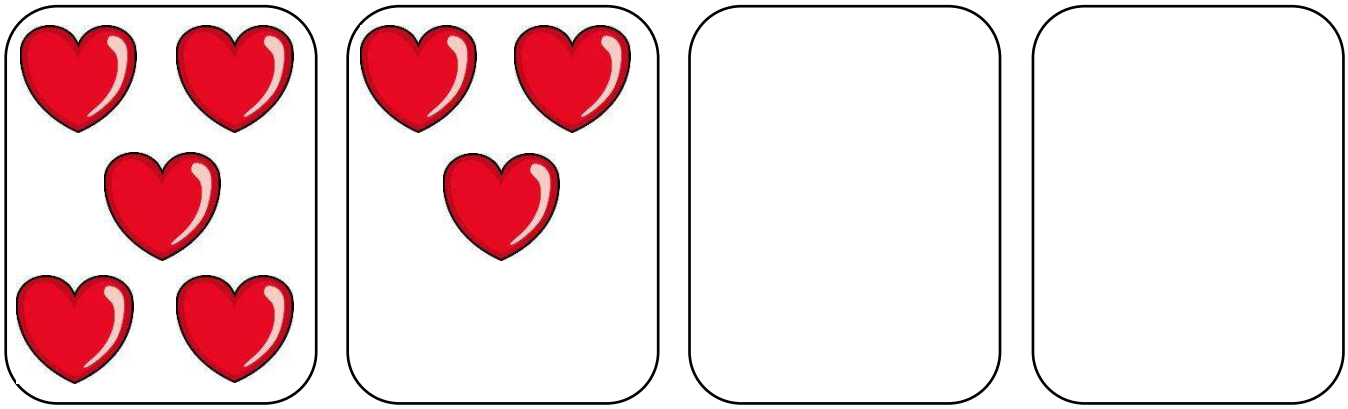

Millie is drawing 4 equal groups of 5. Please can you complete her drawing.

3.

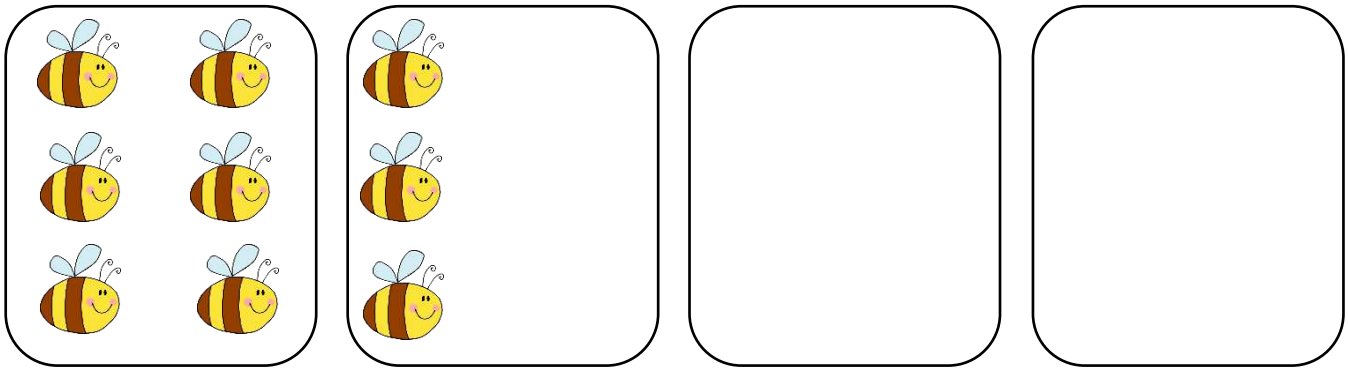

Fred is drawing 4 equal groups of 6. Please can you complete his drawing.

Name:

© URBrainy.com
some images © Graphics Factory.com

Equal groups (2)

Maths worksheets from urbrainy.com

1.

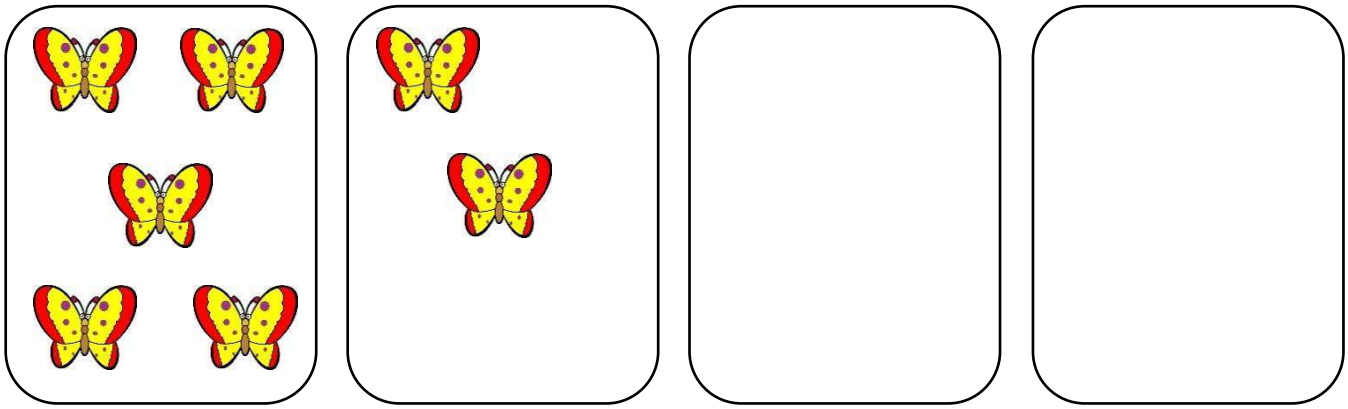

Harry is drawing 4 equal groups of 5. Please can you complete his drawing.

2.

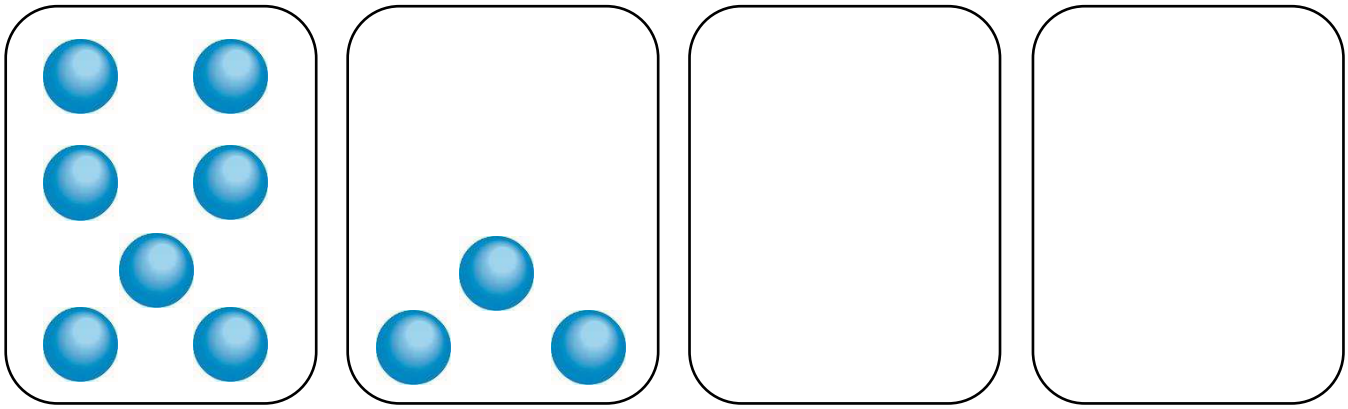

Zara is drawing 4 equal groups of 7. Please can you complete her drawing.

3.

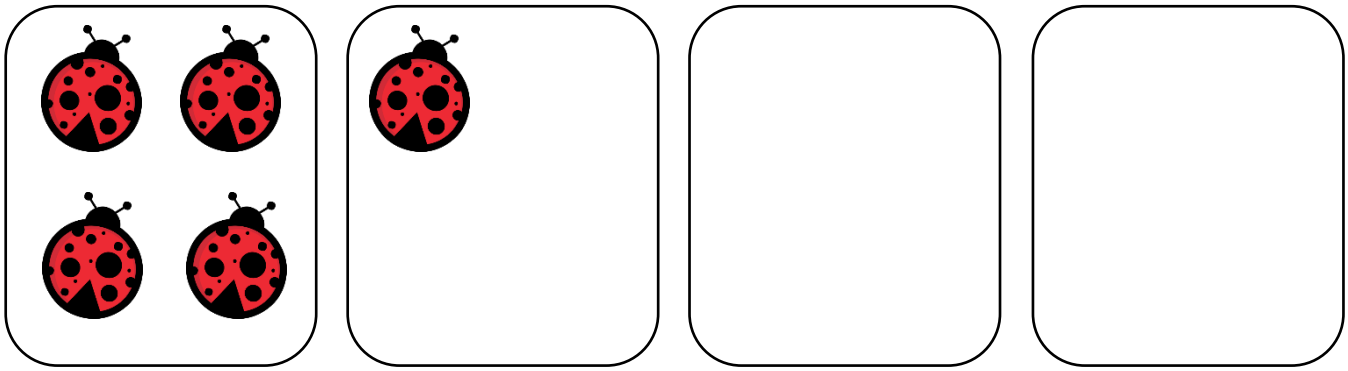

Louise is drawing 4 equal groups of 4. Please can you complete her drawing.

Name:

© URBrainy.com
some images © Graphics Factory.com

Answers:

Page 1

1. 4 footballs should be drawn in each box.
2. 3 balloons should be drawn in each box.
3. 5 buttons should be drawn in each box.
4. 2 flowers should be drawn in each box.

Page 2

1. 7 mushrooms should be drawn in each box.
2. 5 hearts should be drawn in each box.
3. 6 bees should be drawn in each box.

Page 3

1. 5 butterflies should be drawn in each box.
2. 7 balls should be drawn in each box.
3. 4 ladybirds should be drawn in each box.

© URBrainy.com
some images © Graphics Factory.com